# Cumulative Frequency Diagrams

SCAN ME

REVISE THIS TOPIC

CHECK YOUR ANSWERS

SCAN ME

**1**

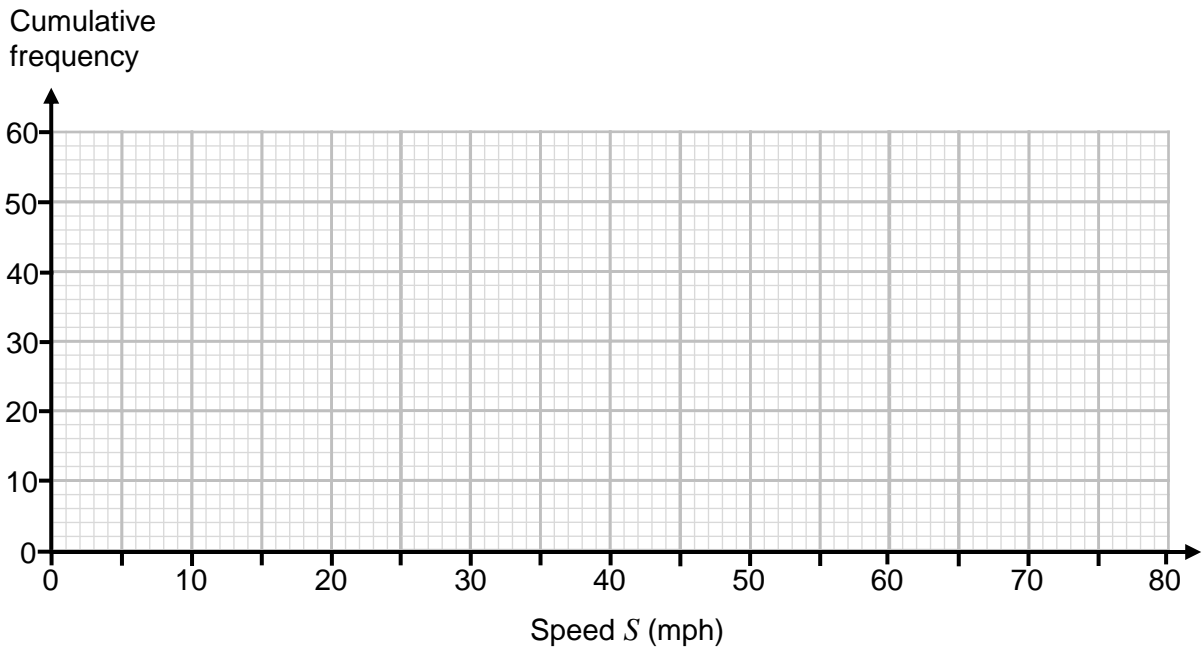

Here is some information about the speeds of 60 cars in miles per hour.

| **Speed, $S$** | **Frequency** |
|---|---|
| $0 < S \leq 20$ | 4 |
| $20 < S \leq 40$ | 13 |
| $40 < S \leq 60$ | 33 |
| $60 < S \leq 80$ | 10 |

| | |
|---|---|
| | |
| | |
| | |
| | |
| | |

Draw a cumulative frequency graph. **[3 marks]**

8



© 1stclassmaths

**2** Here is some information about the masses, in kilograms, of 40 cows in a field.

| Mass, $m$, (kg) | Frequency |
|---|---|
| $0 < m \leq 200$ | 6 |
| $200 < m \leq 400$ | 8 |
| $400 < m \leq 600$ | 15 |
| $600 < m \leq 800$ | 11 |

| | |
|---|---|
| | |
| | |
| | |
| | |

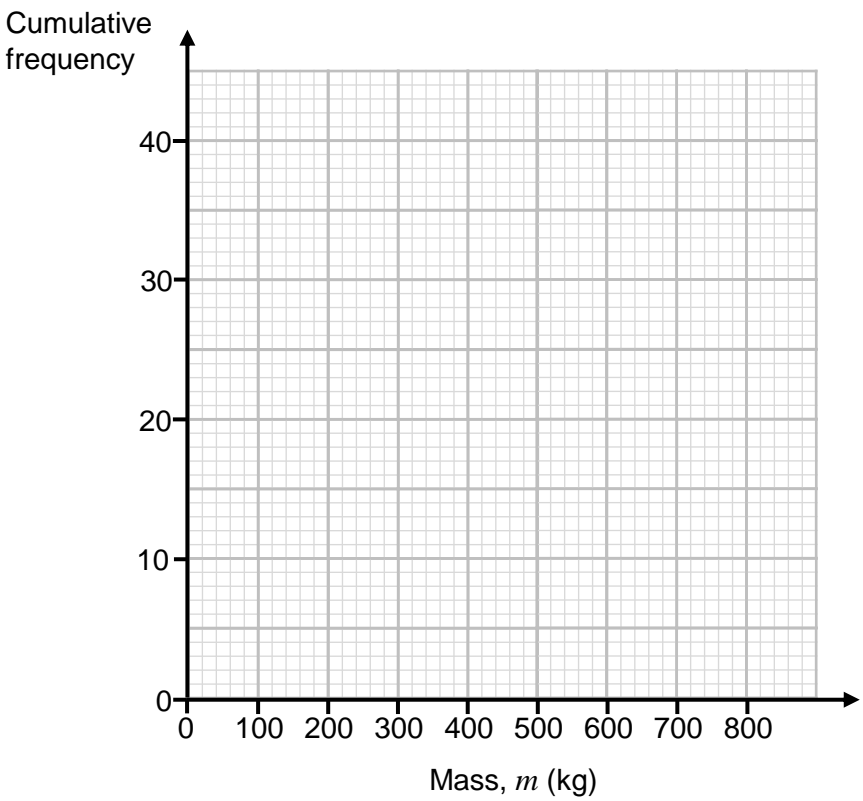

**2 (a)** Draw a cumulative frequency graph. **[3 marks]**

© 1stclassmaths

**2 (b)** Use your graph to estimate the median mass of the 40 cows. **[1 mark]**

Answer _____ kg

**2 (c)** Use your graph to estimate the interquartile range of masses of the 40 cows. **[2 marks]**

Answer _____ kg

**2 (d)** Cows that has a mass of less than 250 kg are considered small cows.

Use your graph to find an estimate for the proportion of the cows in the field that are small cows. **[2 marks]**

Answer _____

8



www.1stclassmaths.com © 1stclassmaths Solutions

**3** Here is some information about the price of 100 items in a shop.

| Price (£$x$) | Frequency |
|---|---|
| $0 \le x < 10$ | 35 |
| $10 \le x < 20$ | 20 |
| $20 \le x < 30$ | 13 |
| $30 \le x < 40$ | 12 |
| $40 \le x < 50$ | 14 |
| $50 \le x < 60$ | 6 |

| | |
|---|---|
| | |
| | |
| | |
| | |
| | |
| | |

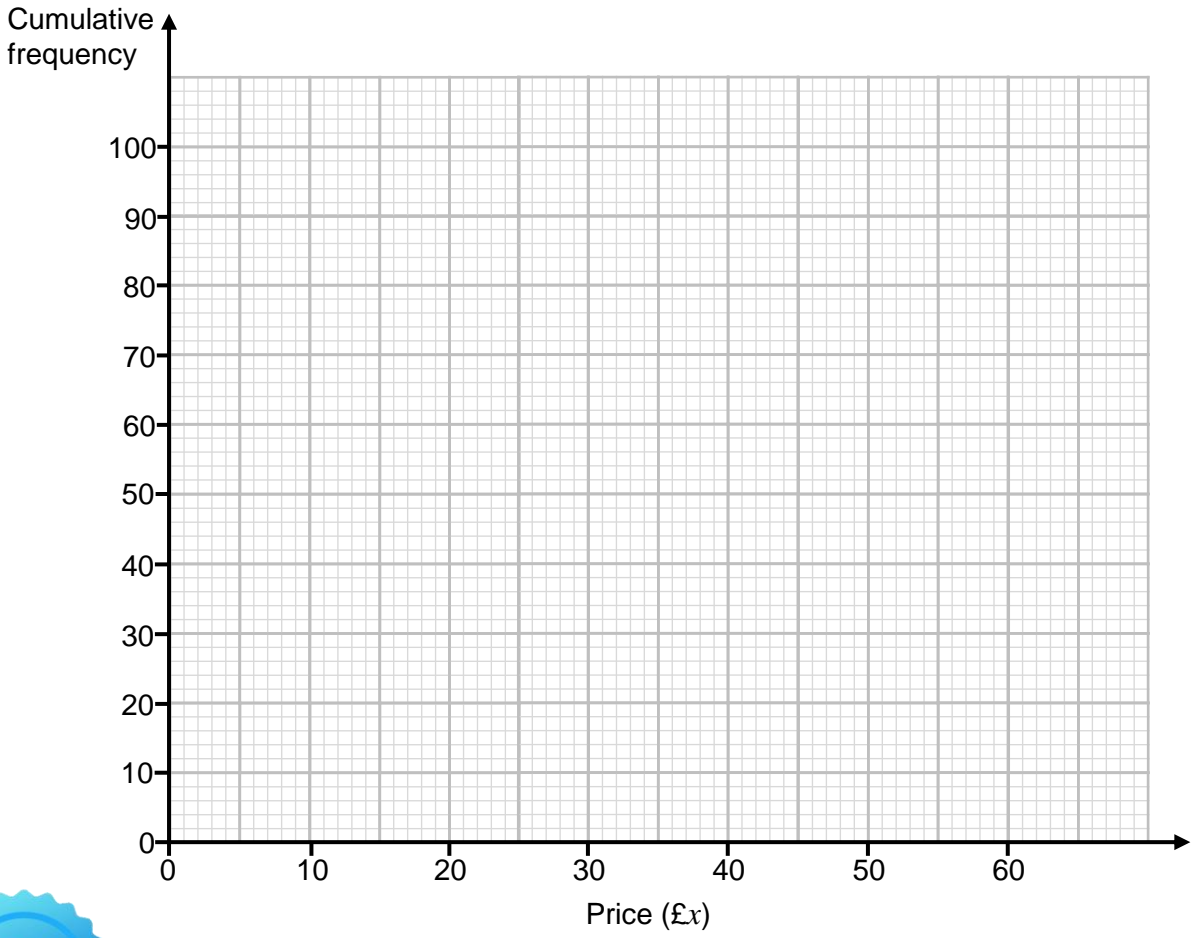

**3 (a)** Draw a cumulative frequency graph. **[3 marks]**

© 1stclassmaths

Solutions

**3 (b)** Use your graph to estimate the median price of the 100 items. **[1 mark]**

Answer £ _____

**3 (c)** Use your graph to estimate the interquartile range of prices of the 100 items. **[2 marks]**

Answer £ _____

**3 (d)** Chris has £23.00
One of the items is selected at random.

Use your graph to estimate the probability that Chris can afford to buy the item. **[2 marks]**

Answer _____

8

**Turn over ►**



© 1stclassmaths

**4** Here is some information about the times taken for 120 people to solve a maths problem.

| Time, $t$, (seconds) | Frequency |
|---|---|
| $0 < t \leq 20$ | 8 |
| $20 < t \leq 40$ | 24 |
| $40 < t \leq 60$ | 33 |
| $60 < t \leq 80$ | 30 |
| $80 < t \leq 100$ | 19 |
| $100 < t \leq 120$ | 6 |

| | |
|---|---|
| | |
| | |
| | |
| | |
| | |
| | |

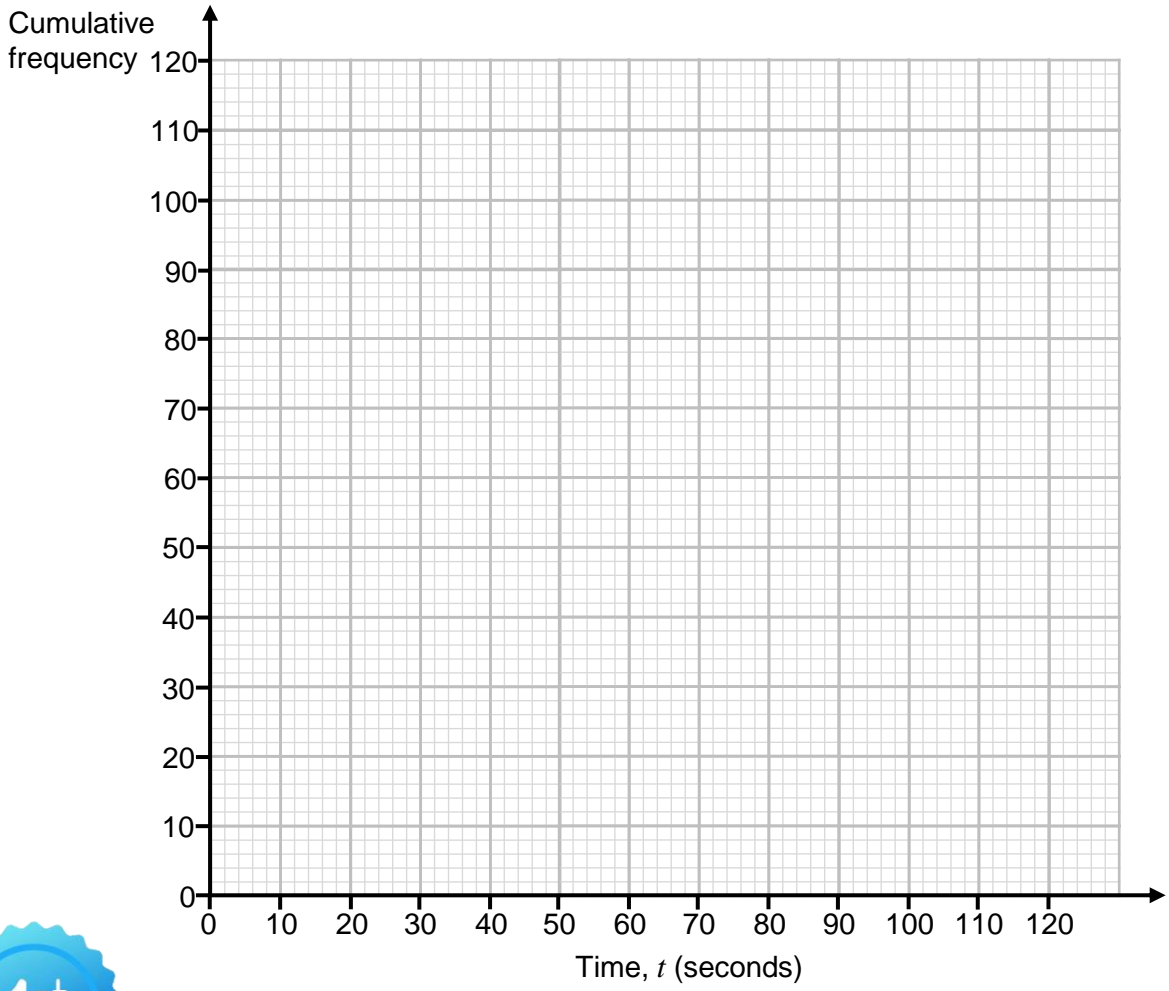

**4 (a)** Draw a cumulative frequency graph. **[3 marks]**

© 1stclassmaths

**4 (b)** Use your graph to estimate the median time taken by the 120 people. **[1 mark]**

Answer _____ seconds

**4 (c)** Use your graph to estimate the interquartile range of times taken to solve the maths problem. **[2 marks]**

Answer _____ seconds

**4 (d)** Everyone who solved the problem in less than 25 seconds wins a prize.

Use your graph to find an estimate for the percentage of people that won a prize. **[2 marks]**

Answer _____ %

8



www.1stclassmaths.com © 1stclassmaths Solutions

**5**

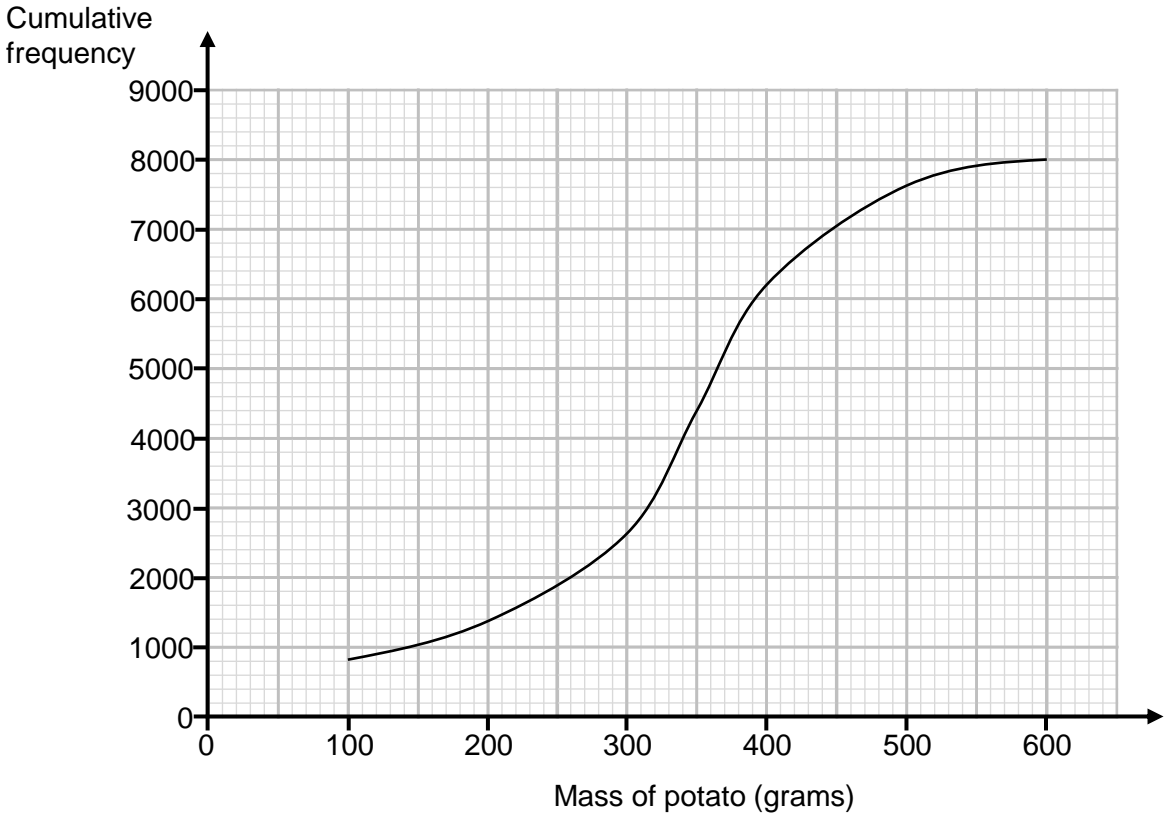

The cumulative frequency diagram shows information about the masses, in grams, of the potatoes that a farmer harvests.

**5 (a)** Use your graph to estimate the median mass of the potatoes. **[1 mark]**

Answer _____ grams

**5 (b)** The farmer can only sell potatoes that have a mass between 240g and 500g. Use your graph to work out an estimate for the number of potatoes from that harvest that the farmer can sell. **[2 marks]**

Answer _____ potatoes



© 1stclassmaths

Solutions

**6**

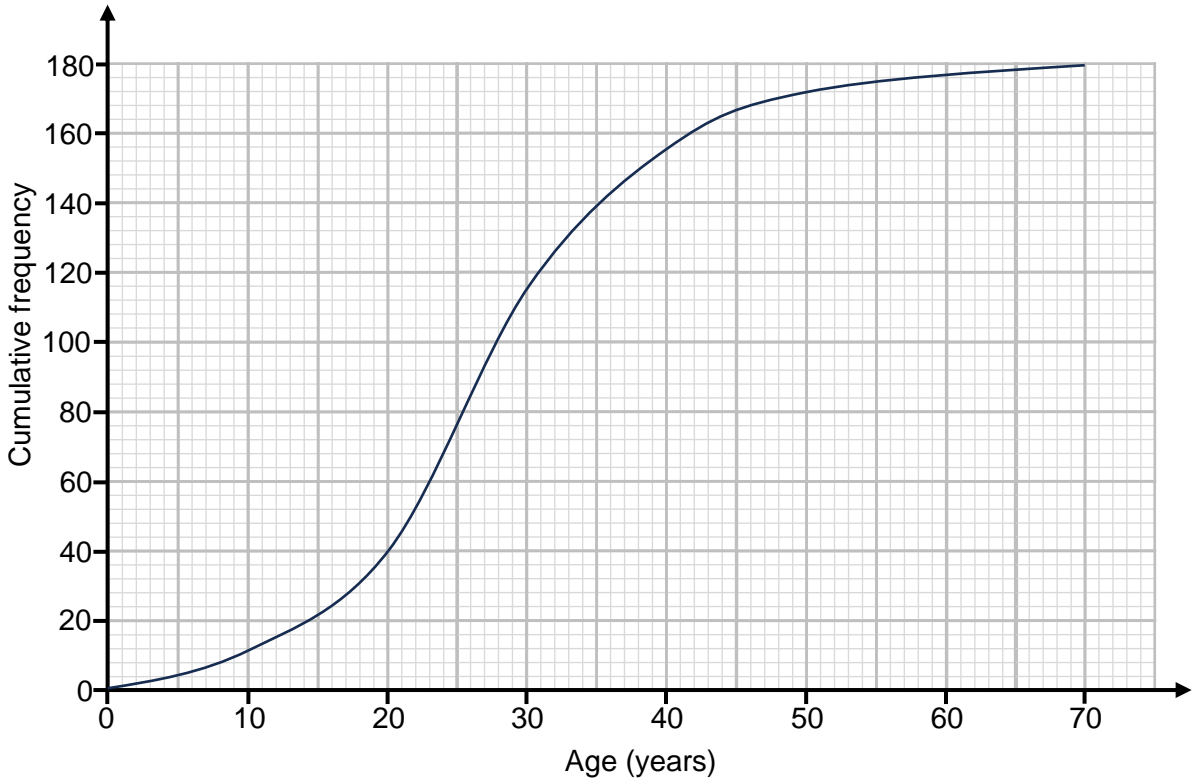

The cumulative frequency diagram shows information about the ages, in years, of 180 people attending a cinema to watch a film.

The prices of different tickets are shown in the table below.

| Child (18 years and under) | General Ticket | Senior (60 years and over) |
|---|---|---|
| £6.50 | £9.50 | £7.50 |

Use the graph to work out an estimate for the total amount of money the cinema receives in ticket sales for the showing of this film.

**[4 marks]**

Answer £ _____

7

**Turn over ►**



© 1stclassmaths

Solutions

**7** Peter throws the javelin 48 times and records the distances.
Here is some information about the distances $d$, in metres of his 48 throws.

| **Distance, $d$, (m)** | $0 < d \leq 15$ | $15 < d \leq 30$ | $30 < d \leq 45$ | $45 < d \leq 60$ |
|---|---|---|---|---|
| **Frequency** | $a$ | $b$ | $c$ | $d$ |

**7 (a)** $a : b : c : d = 1 : 2 : 5 : 4$

Complete the cumulative frequency table. **[3 marks]**

| **Distance, $d$, (m)** | $d \leq 15$ | $d \leq 30$ | $d \leq 45$ | $d \leq 60$ |
|---|---|---|---|---|
| **Cumulative Frequency** | | | | |

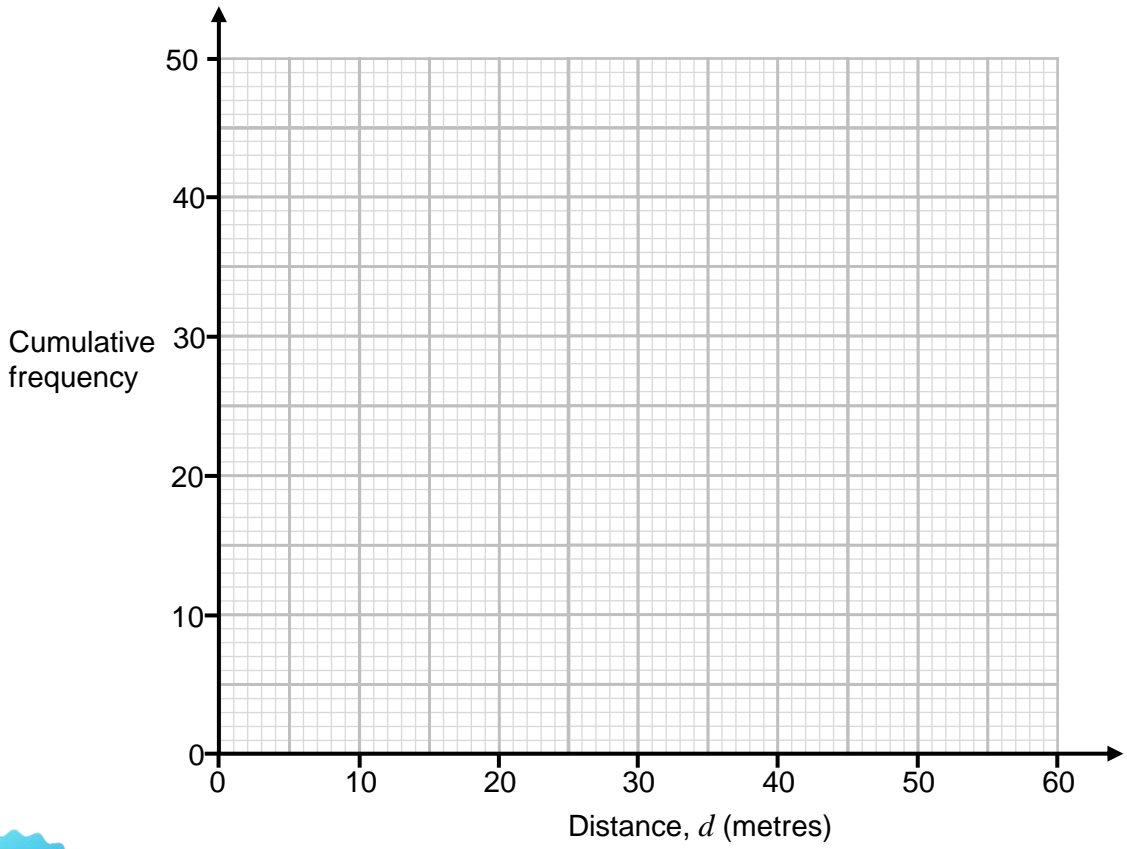

**7 (b)** Draw a cumulative frequency graph for this information. **[2 marks]**

5


© 1stclassmaths
Solutions